6.3

ath 2 – Trig Ratios WS Name: _____

I. Complete the chart below about each given right triangle. <u>Keeps answers completely simplified</u>!

Given Right Triangle	Work to Find Missing Side	THREE trig ratios for angle θ
1.) 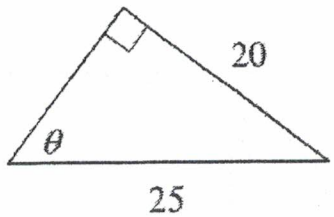		
2.) 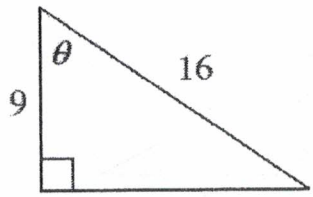		
3.) 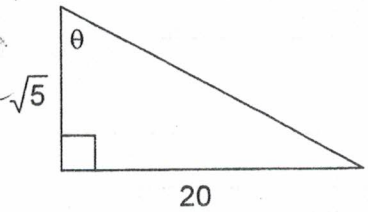		
4.) 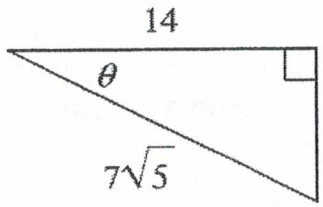		
5.) 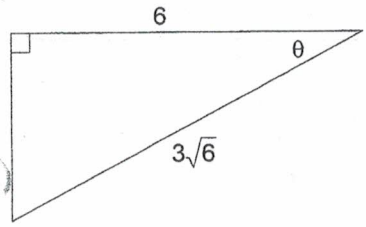		

II. Find the missing side x or missing angle (θ). Round to tenth place. MUST SHOW WORK!!

6.)

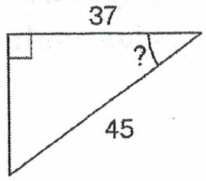

7.)

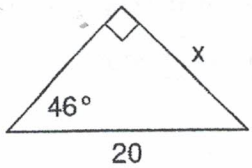

8.)

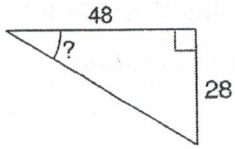

9.)

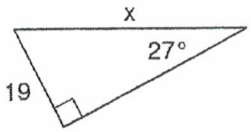

10.)

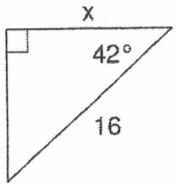

11.)

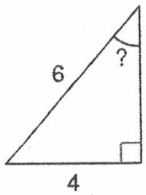

12.)

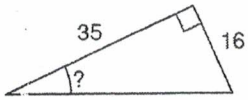

13.)

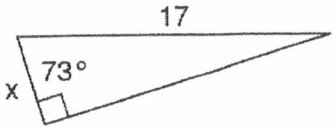

14.)

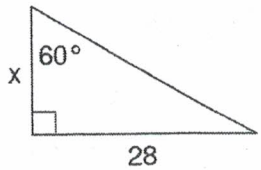

15.)

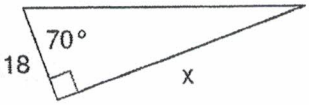

16.)

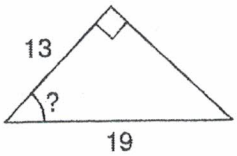

17.)

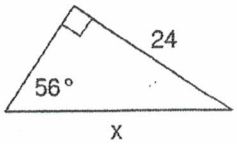

18.)

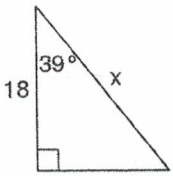

19.)

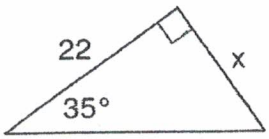

20.)

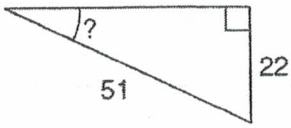

III. Using multiple steps, find side x or angle θ. Round to tenth place. MUST SHOW WORK!!

21.)

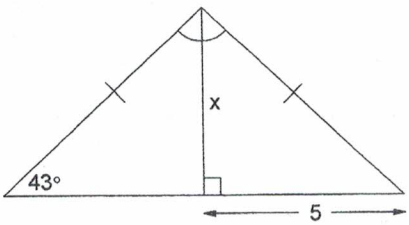

22.)

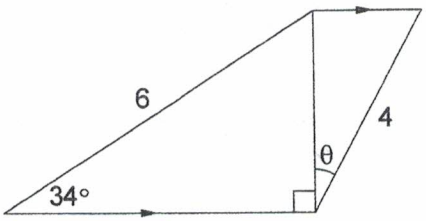

23.)

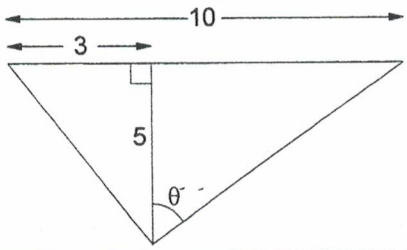

24.)

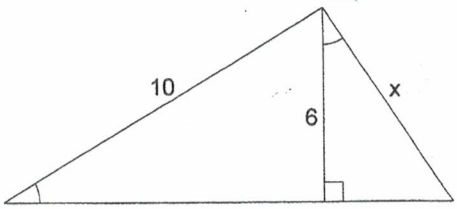